Kindergarten
Math Summer Activities

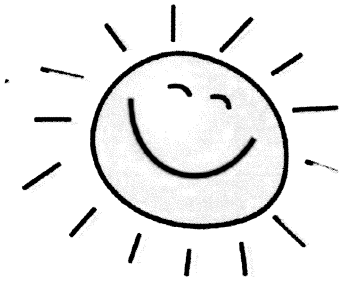

Count the number of objects below.

Then, write the number that matches the picture.

1. 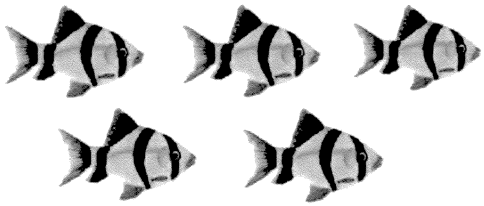

_____

-- -- -- -- -- -- --

_____

2. 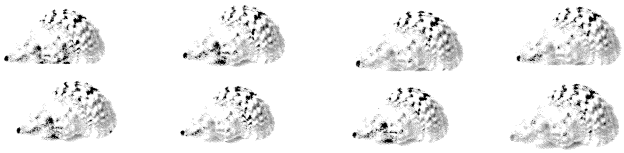

_____

-- -- -- -- -- -- --

_____

3. 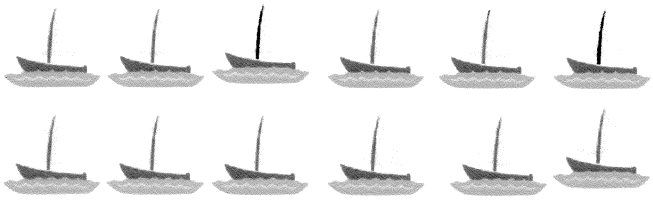

_____

-- -- -- -- -- -- --

_____

4. 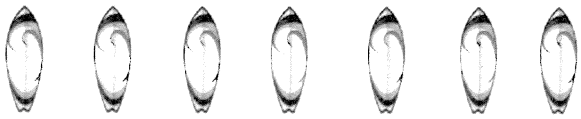

_____

-- -- -- -- -- -- --

_____

5. 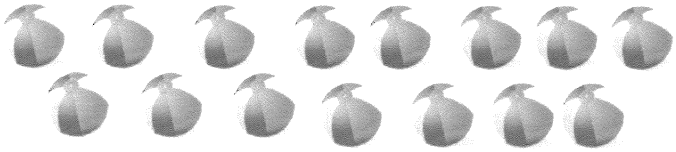

_____

-- -- -- -- -- -- --

_____

Write the missing number. Copy the numbers in the boxes below each number.

1		3		5		7			10

	12			15		17		19	20

Make sets with the teddy bears that combine to be a set of 10.

Starting amount	Amount needed to make 10
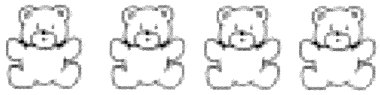	
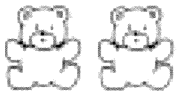	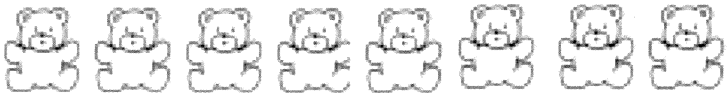
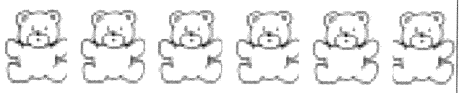	
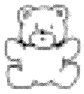	
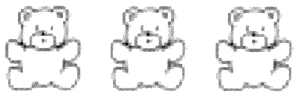	
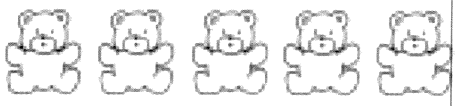	

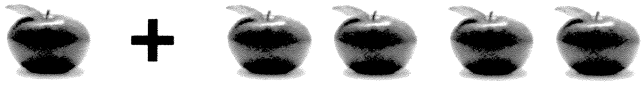

Count the objects and write how many in all.

_____

-- -- -- -- -- -- --

_____

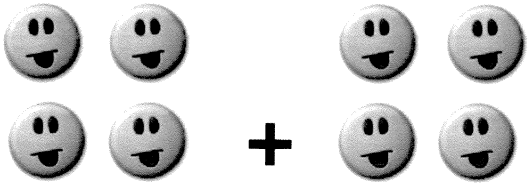

_____

-- -- -- -- -- -- --

_____

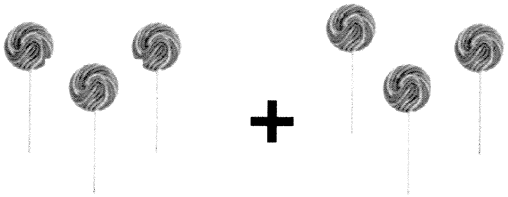

_____

-- -- -- -- -- -- --

_____

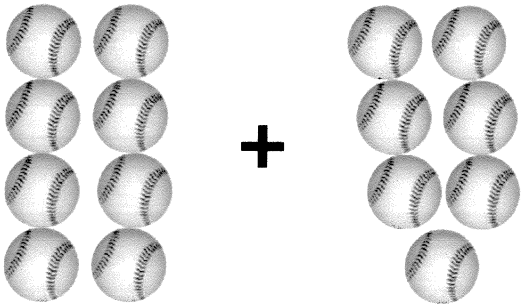

_____

-- -- -- -- -- -- --

_____

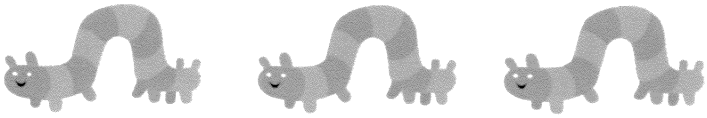

Count the objects and write the number that shows one fewer.

_____

-- -- -- -- -- -- --

_____

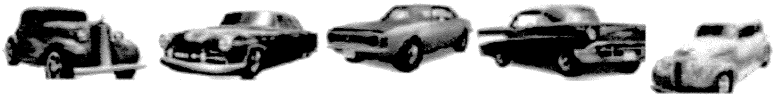

_____

-- -- -- -- -- -- --

_____

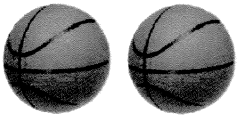

_____

-- -- -- -- -- -- --

_____

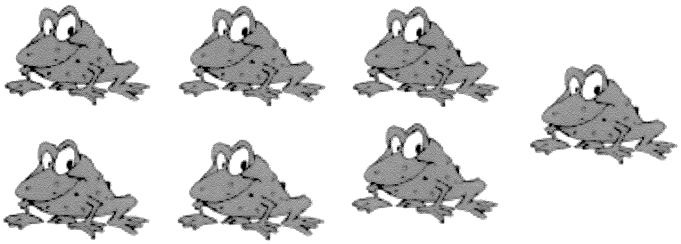

Count the objects and write the number that shows one more.

_____

-- -- -- -- -- -- --

_____

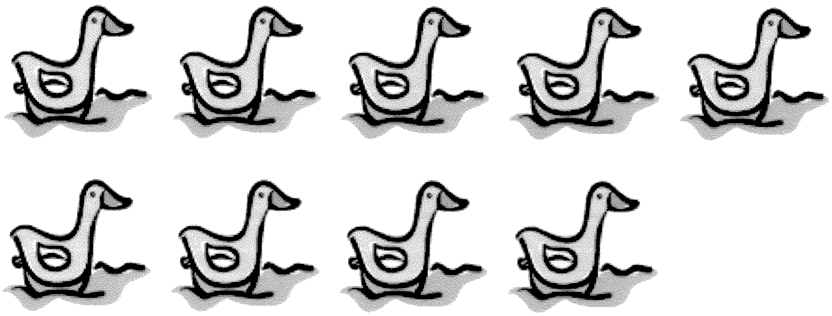

_____

-- -- -- -- -- -- --

_____

Shapes, shapes, and more shapes

Tonya drew this picture. How many triangles did she use? _____

How many circles? _____ How many rectangles? _____

Draw another picture in the box below using the different shapes.

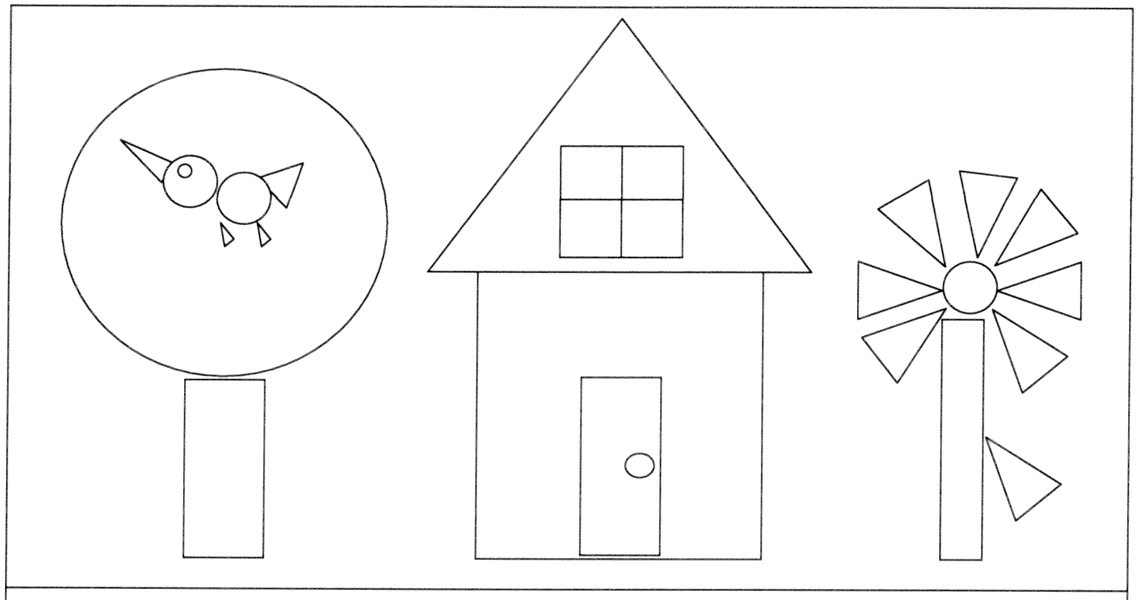

Use the shapes below. Draw each shape in the box that it belongs in.

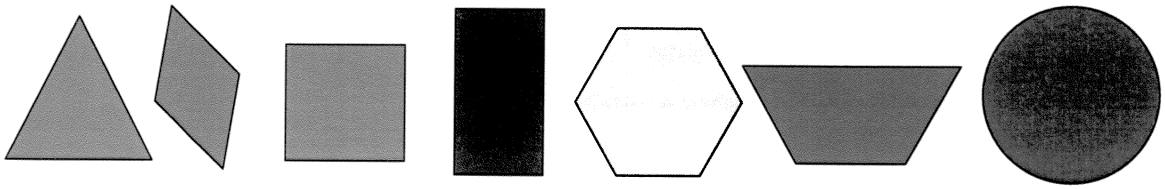

Shapes with 3 sides

Shapes with 4 sides

Shapes with 6 sides

Shapes with curves

Cut the numbers, practice putting the numbers in order from greatest to least.

1	2	3	4	5	6	7	8	9	10
11	12	13	14	15	16	17	18	19	20

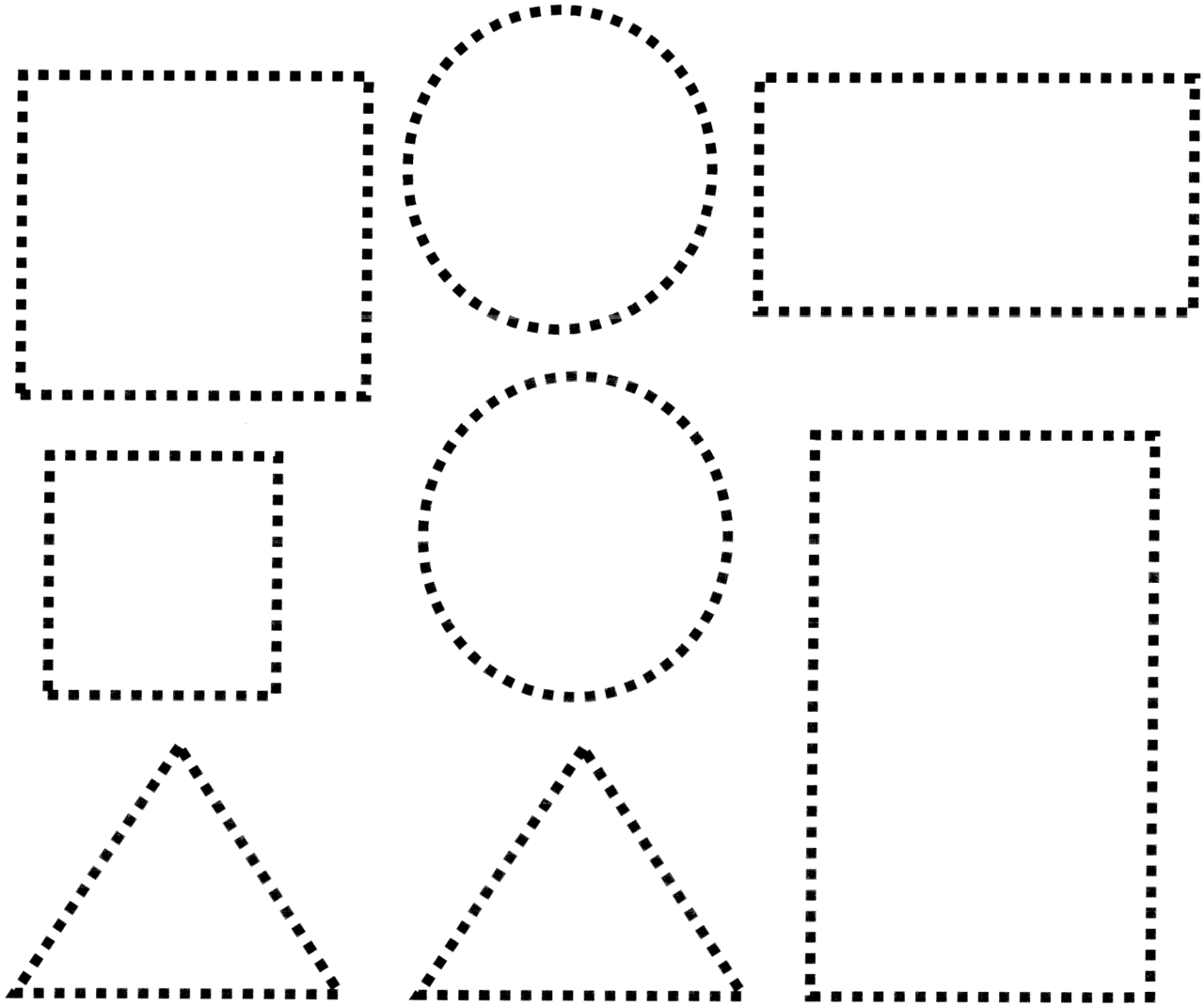

Trace and cut the shapes, and make as many pictures as you want with them.